Naming Fractions

Name:

Determine which letter best describes the shaded portion.

1)

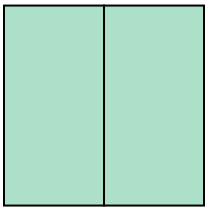

A. two-halves
B. one-fourth
C. one-half

2)

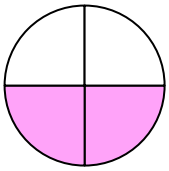

A. two-fourths
B. two-halves
C. one-half

3)

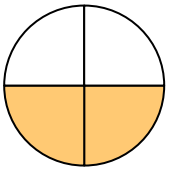

A. two-quarters
B. two-halves
C. one-quarter

4)

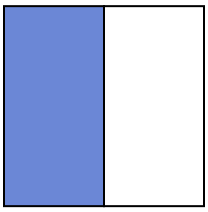

A. three-quarters
B. one-half
C. four-fourths

5)

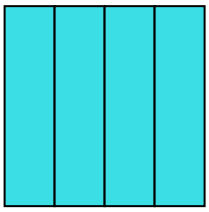

A. two-quarters
B. four-quarters
C. two-halves

6)

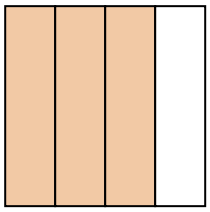

A. one-half
B. three-fourths
C. two-halves

7)

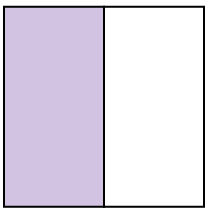

A. three-quarters
B. four-fourths
C. one-half

8)

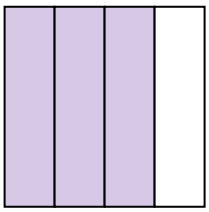

A. three-quarters
B. one-half
C. two-halves

9)

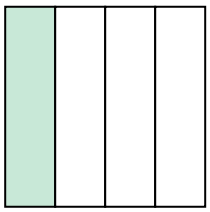

A. four-fourths
B. one-fourth
C. two-halves

Answers

1. _____
2. _____
3. _____
4. _____
5. _____
6. _____
7. _____
8. _____
9. _____

1-9	89	78	67	56	44	33	22	11	0

Naming Fractions

Name: **Answer Key**

Determine which letter best describes the shaded portion.

1)

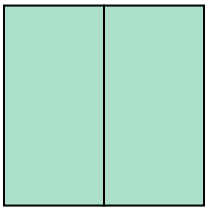

A. two-halves
B. one-fourth
C. one-half

2)

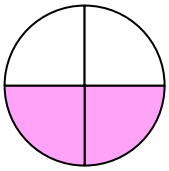

A. two-fourths
B. two-halves
C. one-half

3)

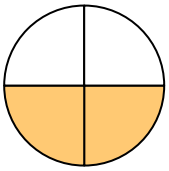

A. two-quarters
B. two-halves
C. one-quarter

4)

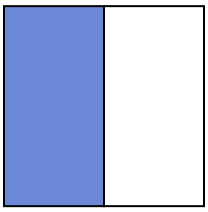

A. three-quarters
B. one-half
C. four-fourths

5)

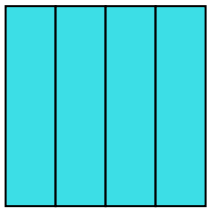

A. two-quarters
B. four-quarters
C. two-halves

6)

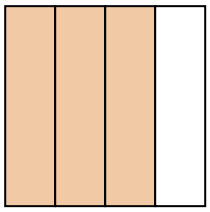

A. one-half
B. three-fourths
C. two-halves

7)

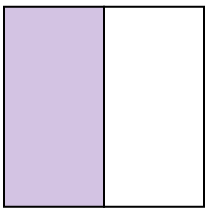

A. three-quarters
B. four-fourths
C. one-half

8)

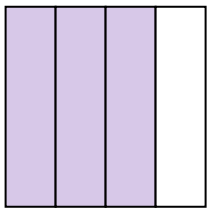

A. three-quarters
B. one-half
C. two-halves

9)

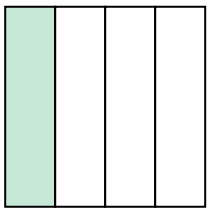

A. four-fourths
B. one-fourth
C. two-halves

Answers

1. A
2. A
3. A
4. B
5. B
6. B
7. C
8. A
9. B

1-9	89	78	67	56	44	33	22	11	0